6C Meanders **

Name **Class**

These eight boxes show how meanders and oxbow lakes are formed.
But they are in the wrong order!

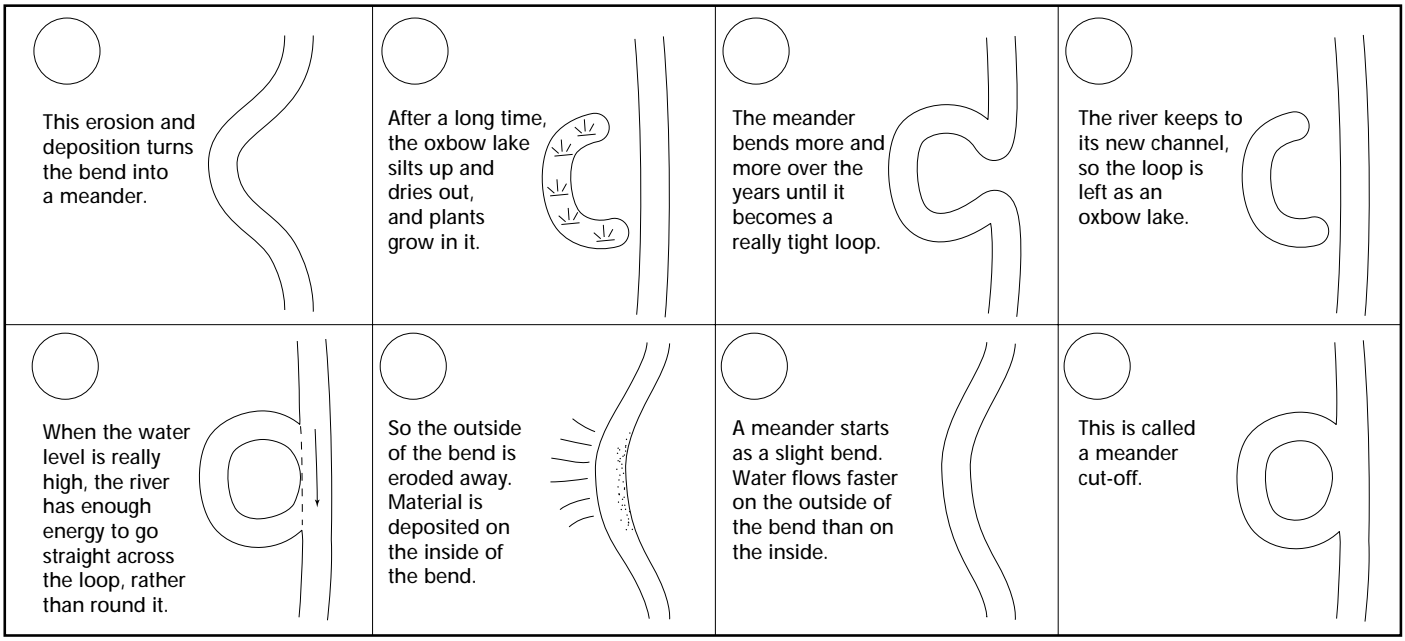

1 Cut out the boxes and put them in the right order.

2 Write the numbers 1 to 8 in the circles, to show the right order.

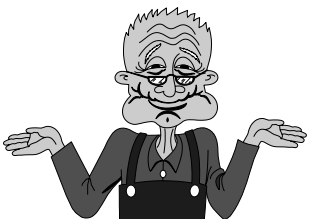

3 Stick the boxes in the right order in your exercise book, and colour them in.

Now meet Albert.

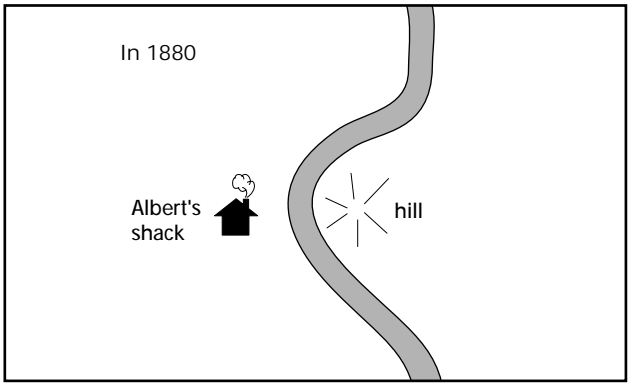

In 1800 Albert lived in a shack on a bend in the Mississippi River.
He invented a time machine and travelled to the year 2000.

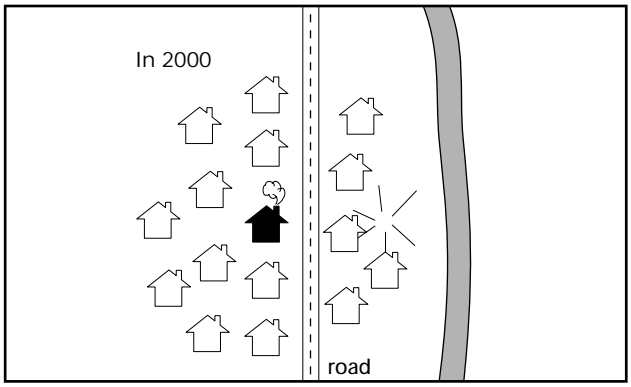

His shack is still there – and a little town has grown up around it.
But the river seems to have moved! Albert is rather confused.

In your exercise book

4 Write Albert a letter (with diagrams) explaining what has happened to the river.
You need to tell him about meanders, water speed, erosion, deposition and oxbow lakes.

© OUP: this may be reproduced for class use solely within the purchaser's school or college